Year 3 Multiplication and Division

Q1. A pack of paper has 150 sheets.

4 children each take 7 sheets.

How many sheets of paper are left in the packet?

Show your method

2 marks

Q2. Write the missing numbers.

150 − ☐ = 87

1 mark

90 × ☐ = 450

1 mark

Q3. Write the **three** missing numbers in this multiplication grid.

×	8	5	
4		20	28
5	40		35
3	24	15	21

2 marks

Q4.

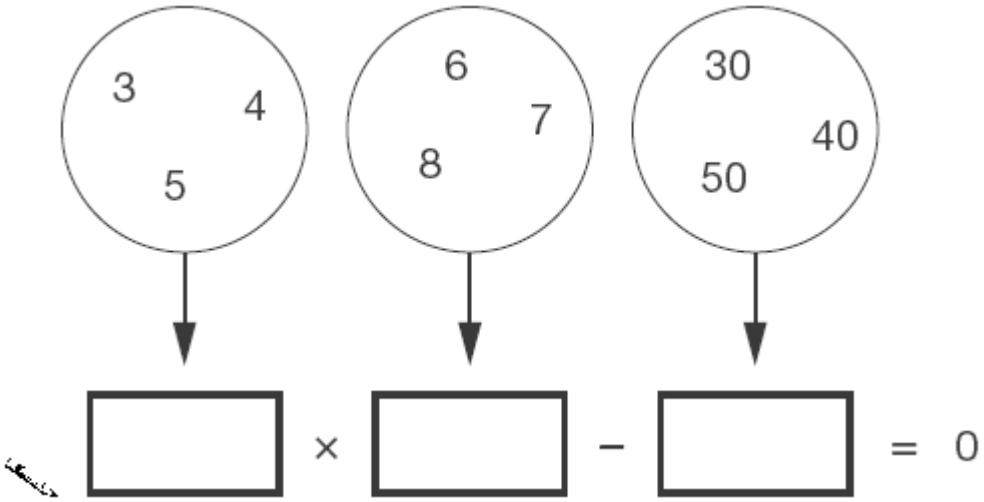

Write one number from each circle to make this calculation correct.

1 mark

Q5.

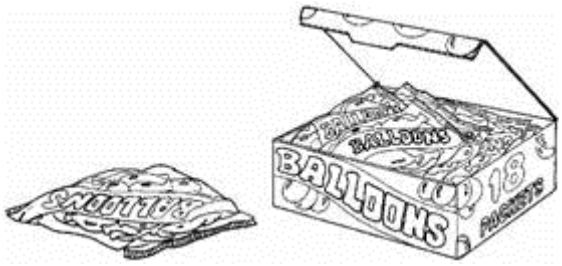

There are **5 balloons** in a **packet**.

There are **18 packets** in a **box.**

How many balloons are there altogether in a **box?**

1 mark

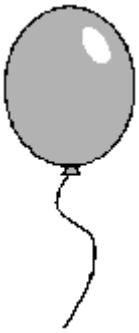

There are 5 balloons in a packet.

Kofi needs **65 balloons**.

How many **packets** does he need?

1 mark

Q6.

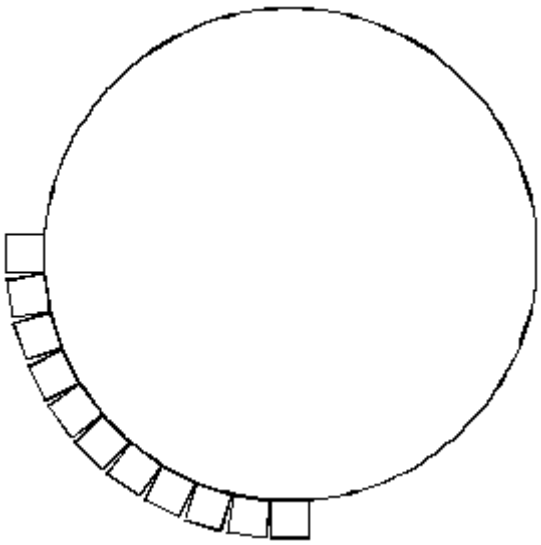

The outside of this circle has 11 squares fitted around part of it.

About how many squares could be fitted around the whole circle?

Tick (✓) the answer.

80 **40** **25** **100** **65**

1 mark

Q7. Write in the missing number.

☐ ÷ 5 = 22

1 mark

Q8. Write what the missing numbers could be.

☐ × ☐ = 150

1 mark

Q9. Write in the **missing** number.

8 × ☐ = 400

1 mark

Q10.

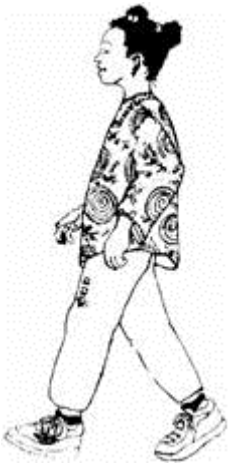

Jenny can walk 103 metres in 1 minute.

How far can she walk in 2 minutes?

metres

1 mark

Resource currently unavailable.