Year 4 Addition and Subtraction

Q1. Write the four missing digits to make this **addition** correct.

		6		8
+	3		9	
	9	0	1	9

2 marks

Q2. Calculate **735 + 2669**.

1 mark

Q3. Calculate **2006 – 289**

1 mark

Q4. Calculate 6247 – 2752

1 mark

Q5. Write the missing numbers.

57 + ☐ = 125

1 mark

5 × ☐ = 175

1 mark

Q6.

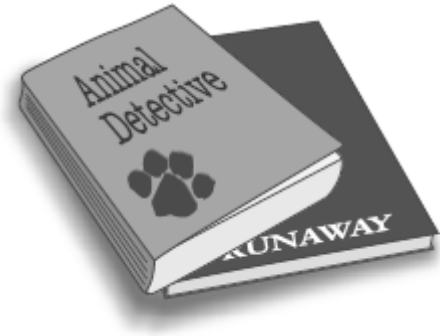

Dev and Joe each buy a book.

Dev pays with a £5 note and gets £1.05 change.

Joe's book costs £7

How much **more** does Joe's book cost than Dev's book?

Show your **working**. You may get a mark

£

2 marks

Q7.

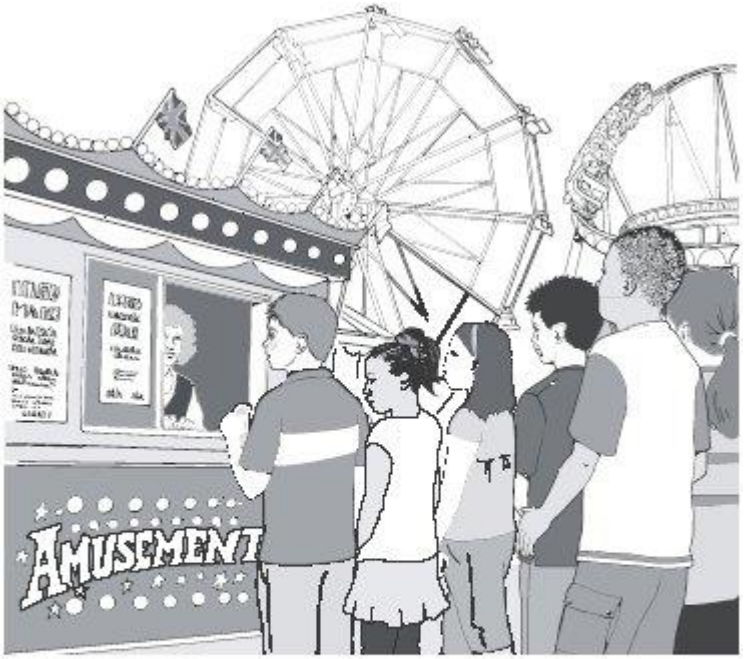

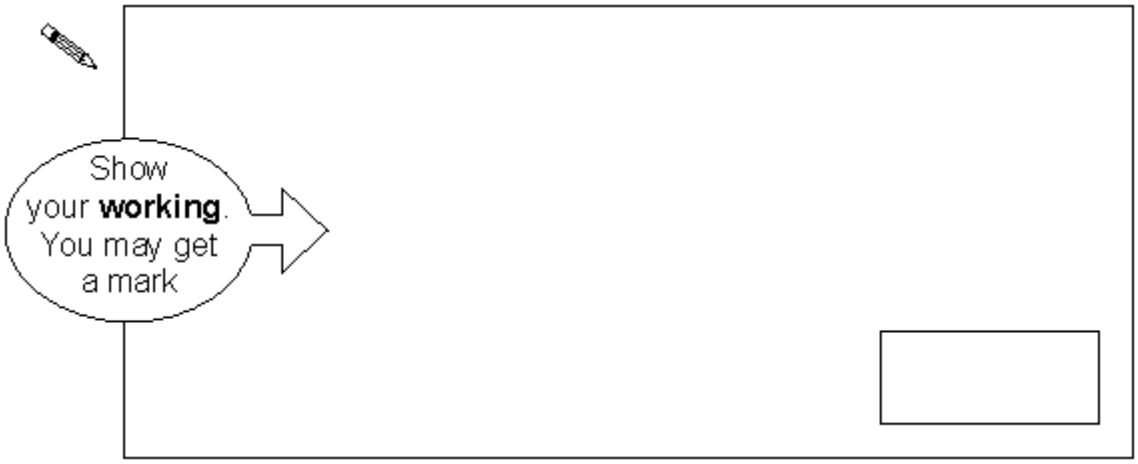

Big Wheel £2.50 each ride	Rollercoaster £1.50 each ride

Liam spends £14 altogether on the Big Wheel and the Rollercoaster.

He goes on the Big Wheel twice.

How many times does he go on the Rollercoaster?

2 marks

Q8.

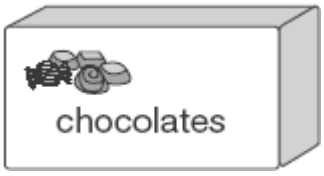

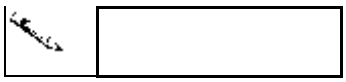

Joe has a box of 72 chocolates.

He gives 18 of the chocolates to his friends.

How many chocolates are left in the box?

1 mark

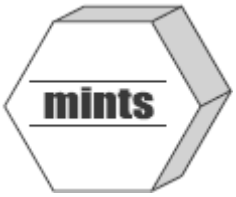

Holly has a box of mints.

She has 10 friends.

She gives them 5 mints each.

She has 13 mints left.

How many mints were in the box at the start?

1 mark

Q9.

$$\begin{array}{r} 3\ 4\ 7\ \square \\ +\ 1\ \square\ 7\ 5 \\ \hline 5\ 0\ 5\ 1 \\ \hline \end{array}$$

2 marks

Q10.

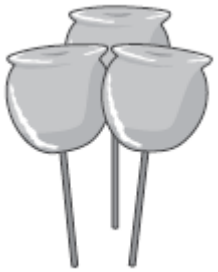

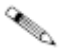

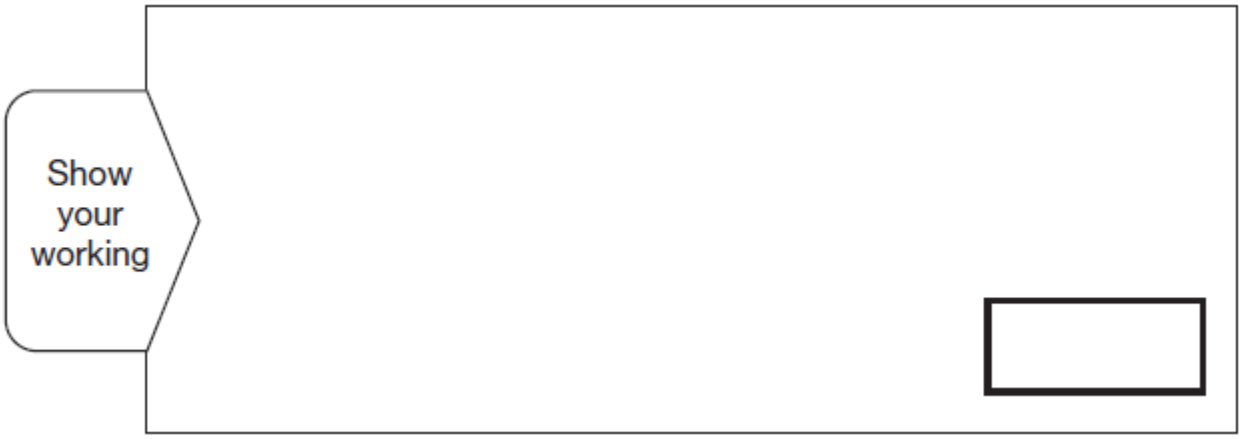

Kirsty, Seb and Mina made toffee apples to sell at the school fair.

They made **80** toffee apples altogether.

Kirsty sold **12** toffee apples.

Seb sold **25** toffee apples.

Mina sold **17** toffee apples.

How many toffee apples were left?

2 marks

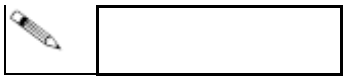

Kirsty sold her 12 toffee apples for 50p each.

How much money did she collect?

1 mark

Q11.

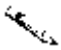

Write in the missing numbers.

$\square + 75 = 90$

1 mark

$4 \times \square = 200$

1 mark

Resource currently unavailable.